QUARTERLY EXAMINATION 2025 - 26

EVS
(RAINBOW SERIES)

Max. Marks: 100

Std - LKG

Time: 2 Hrs

Name of the Student:	Written	Oral	Total
Name of the School:			

I.

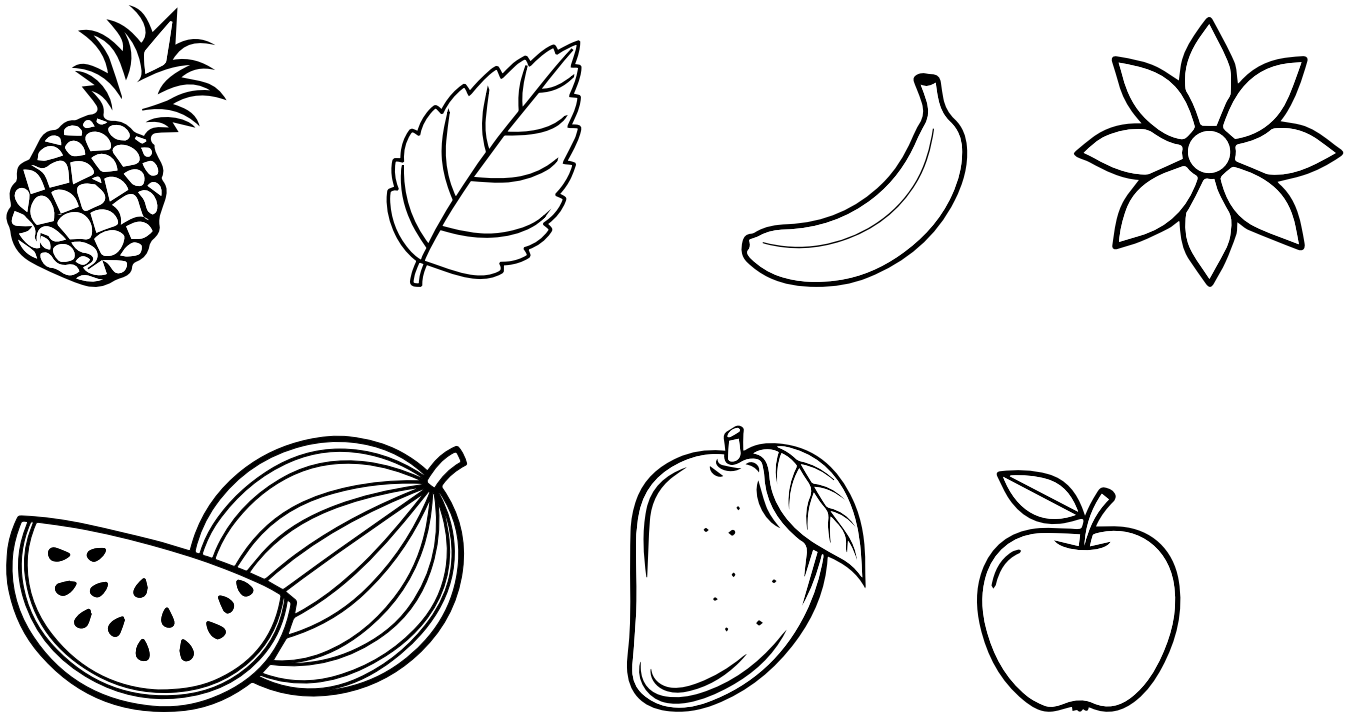

Colour only the fruits: 5 x 2 = 10

II.

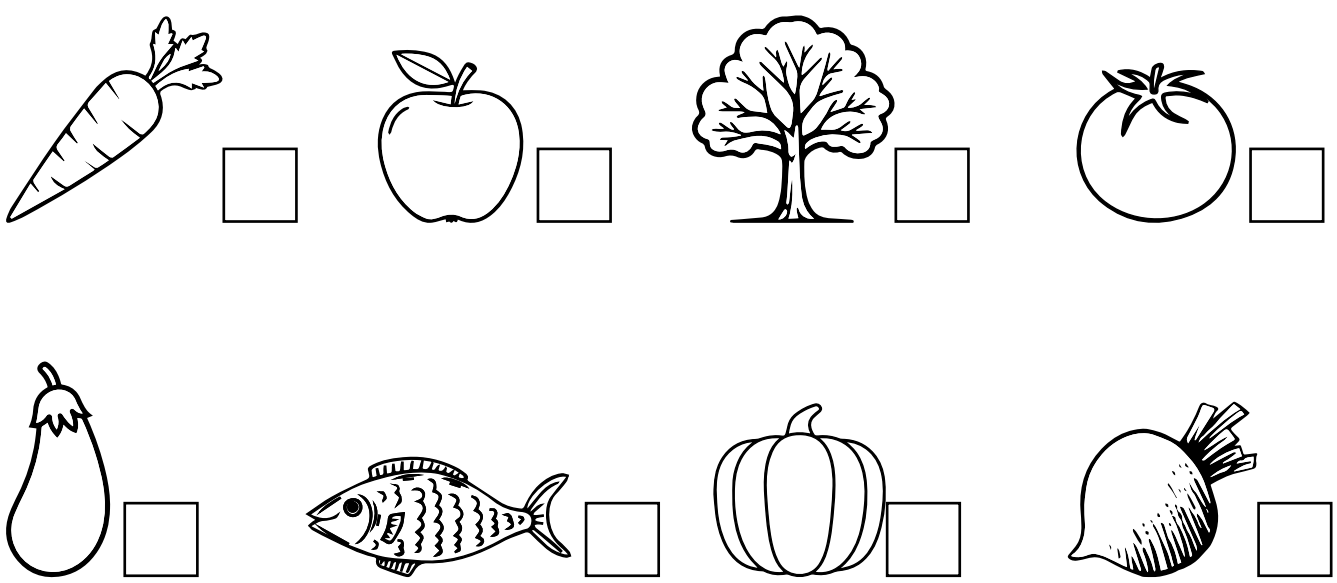

Tick ☑ the vegetables: 5 x 2 = 10

III.

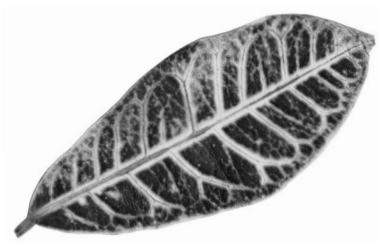

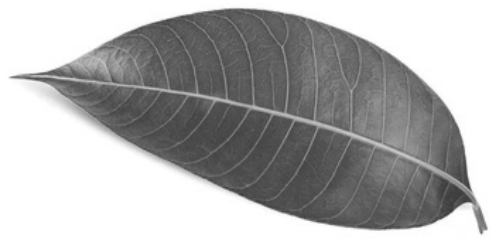

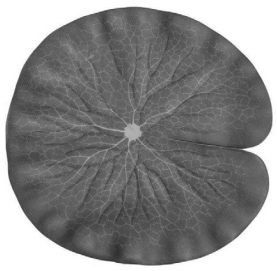

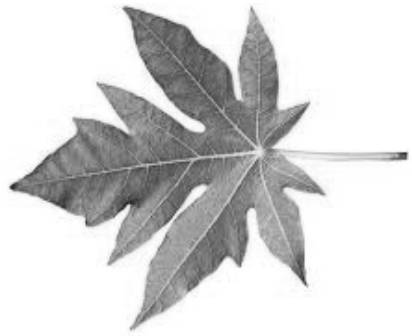

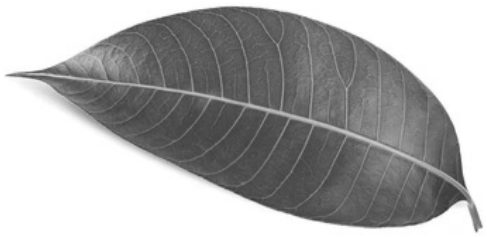

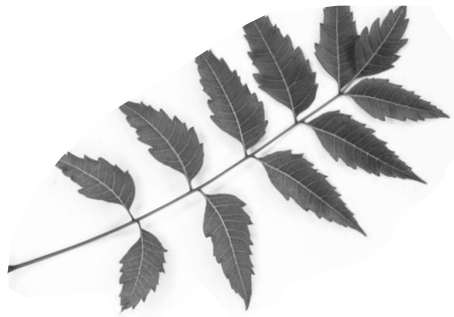

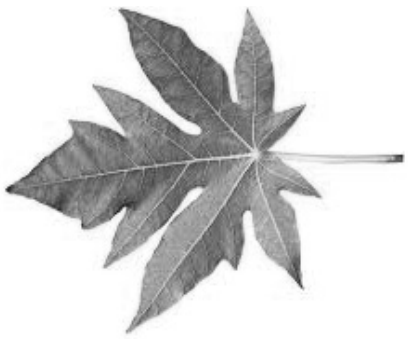

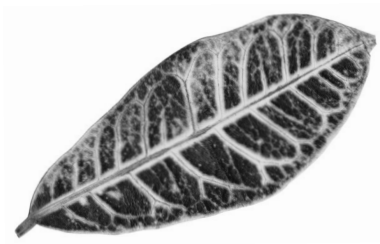

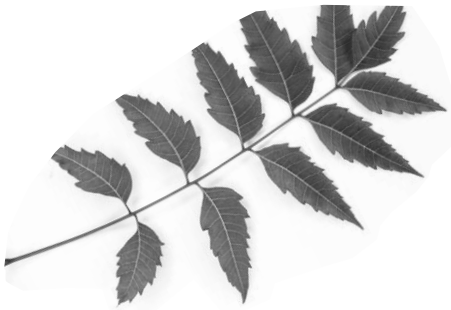

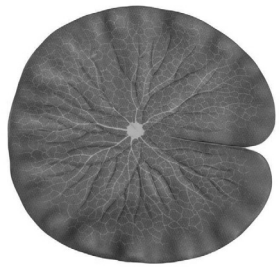

Match the following: 5 x 2 = 10

IV.

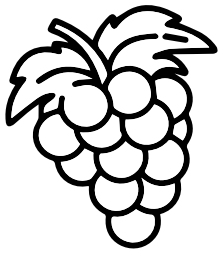

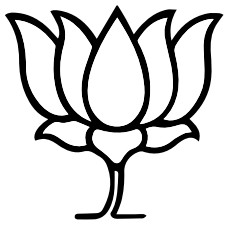

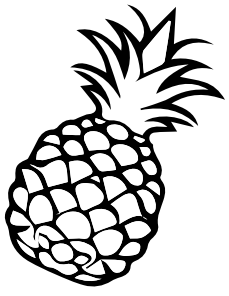

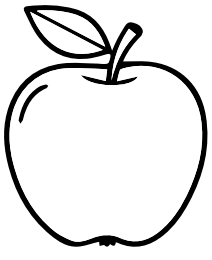

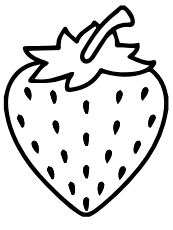

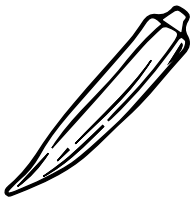

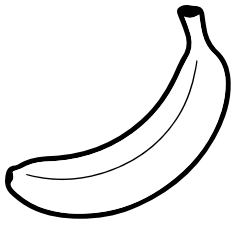

Circle the fruits: 5 x 2 = 10

V.

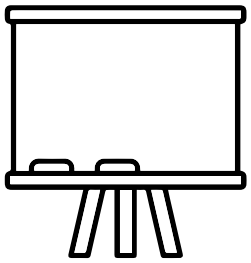

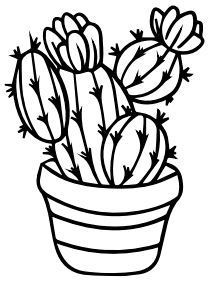

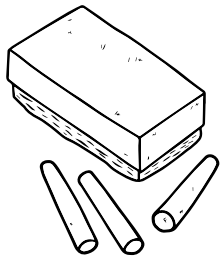

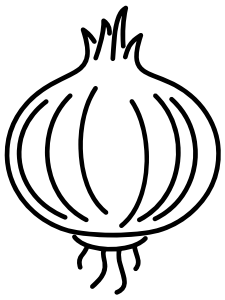

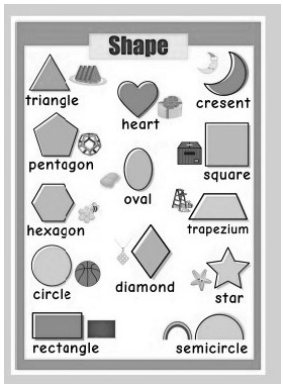

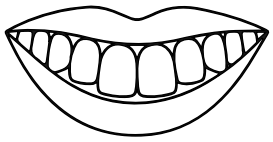

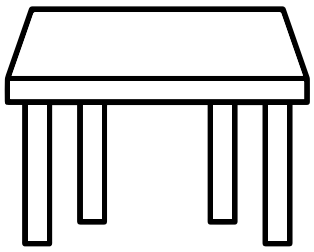

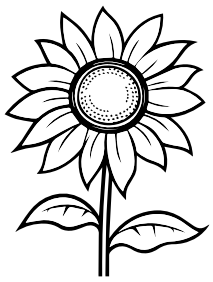

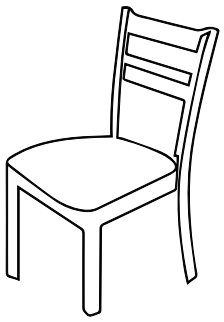

Circle the classroom things: 5 x 2 = 10

VI. Tick ☑ the flowers only: **5 x 2 = 10**

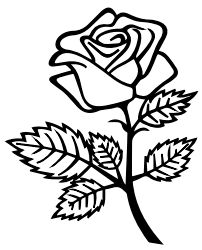 ☐ 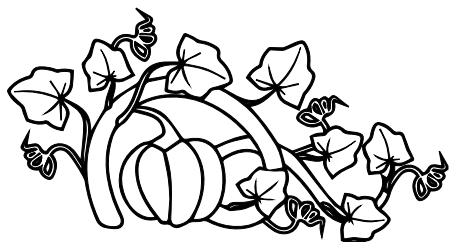 ☐ 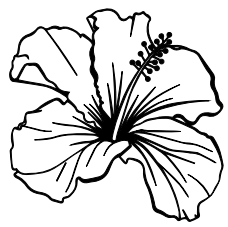 ☐

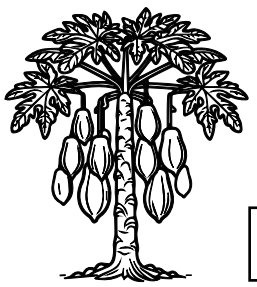 ☐ 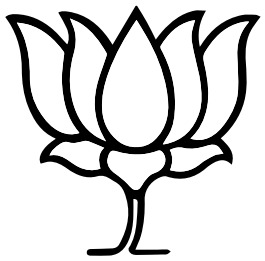 ☐ 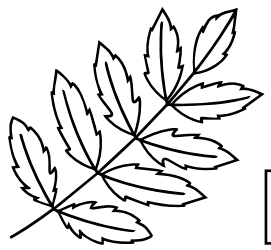 ☐

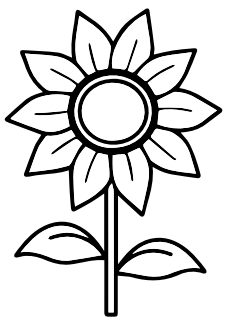 ☐ 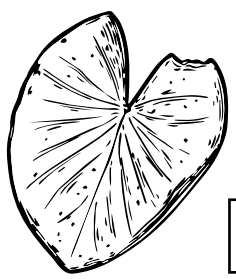 ☐ 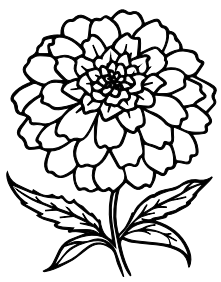 ☐

VII.Oral: **40**

1. Name any five flowers.
2. Name any five plants.
3. Name your family members.
4. Name the things in the classroom.